How many sums? __

$$\begin{array}{r} 3 \\ 2+ \\ \hline 5 \end{array} \quad \begin{array}{r} 3 \\ 2+ \\ \hline 5 \end{array} \quad \begin{array}{r} 3 \\ 2+ \\ \hline 5 \end{array} \quad \begin{array}{r} 3 \\ 2+ \\ \hline 5 \end{array} \quad \begin{array}{r} 3 \\ 2+ \\ \hline 5 \end{array} \quad \begin{array}{r} 3 \\ 2+ \\ \hline 5 \end{array} \quad \begin{array}{r} 3 \\ 2+ \\ \hline 5 \end{array} \quad \begin{array}{r} 3 \\ 2+ \\ \hline 5 \end{array}$$

How many pots? __

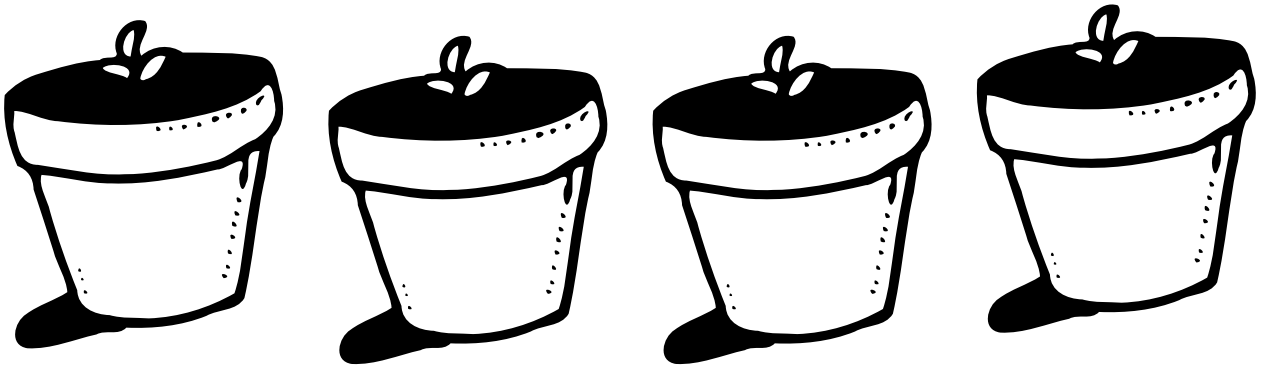

How many sums? 8

$$\begin{array}{r} 3 \\ 2+ \\ \hline 5 \end{array} \quad \begin{array}{r} 3 \\ 2+ \\ \hline 5 \end{array} \quad \begin{array}{r} 3 \\ 2+ \\ \hline 5 \end{array} \quad \begin{array}{r} 3 \\ 2+ \\ \hline 5 \end{array} \quad \begin{array}{r} 3 \\ 2+ \\ \hline 5 \end{array} \quad \begin{array}{r} 3 \\ 2+ \\ \hline 5 \end{array} \quad \begin{array}{r} 3 \\ 2+ \\ \hline 5 \end{array} \quad \begin{array}{r} 3 \\ 2+ \\ \hline 5 \end{array}$$

How many pots? 4

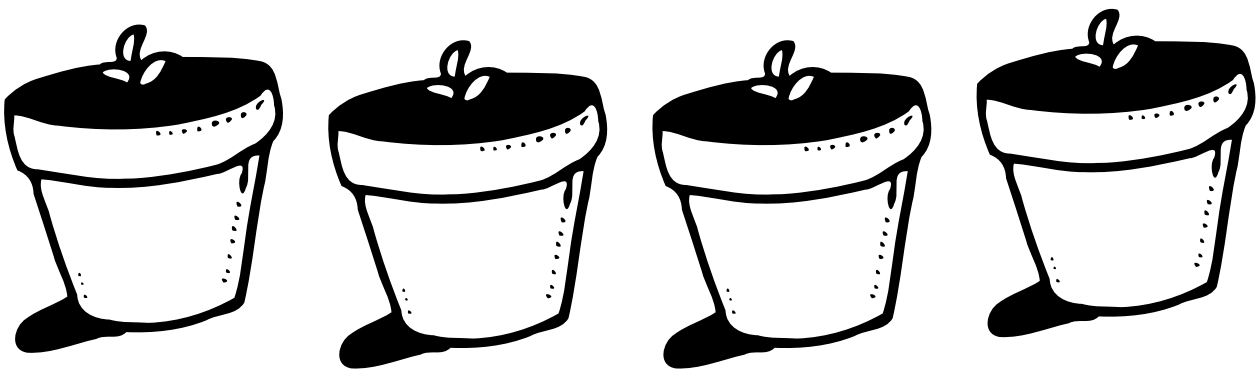

How many bins? __

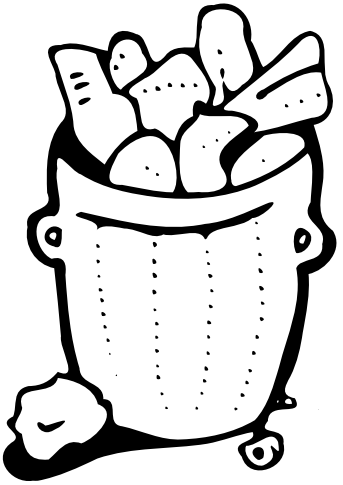

How many cogs? __

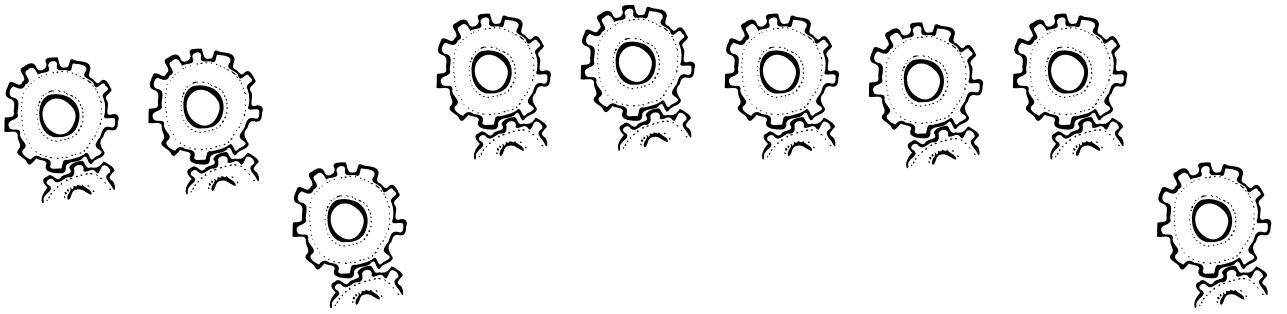

Name

Date

How many bins? 1

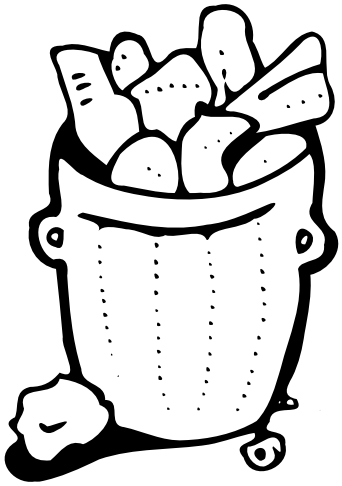

How many cogs? 9

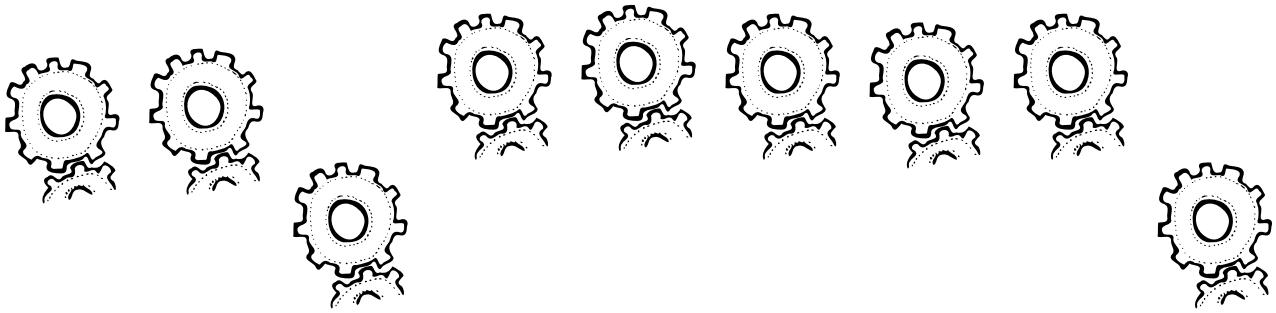

How many hats? __

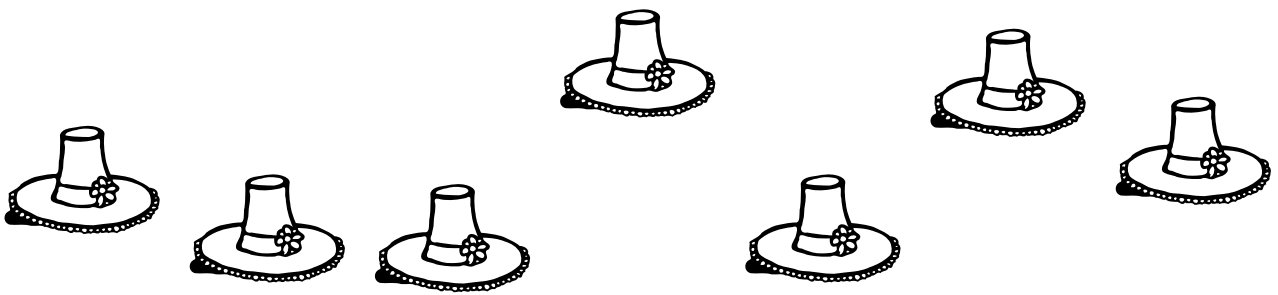

How many cogs? __

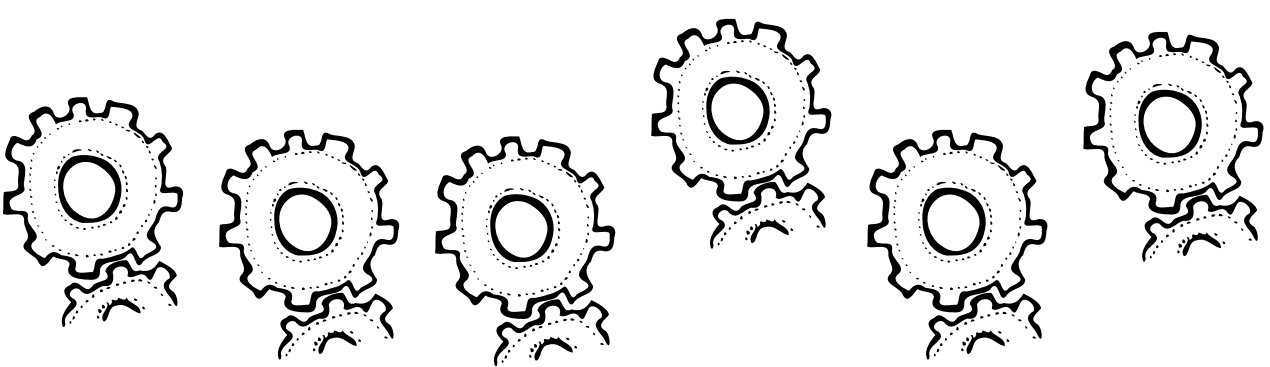

Name

Date

How many hats? 7

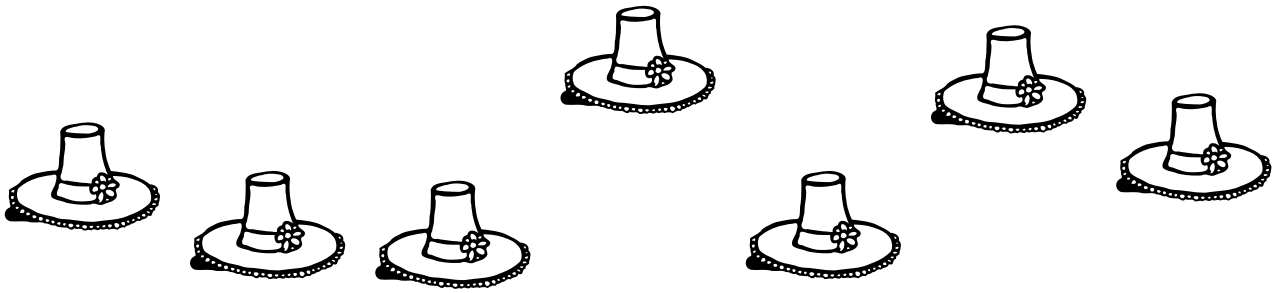

How many cogs? 6

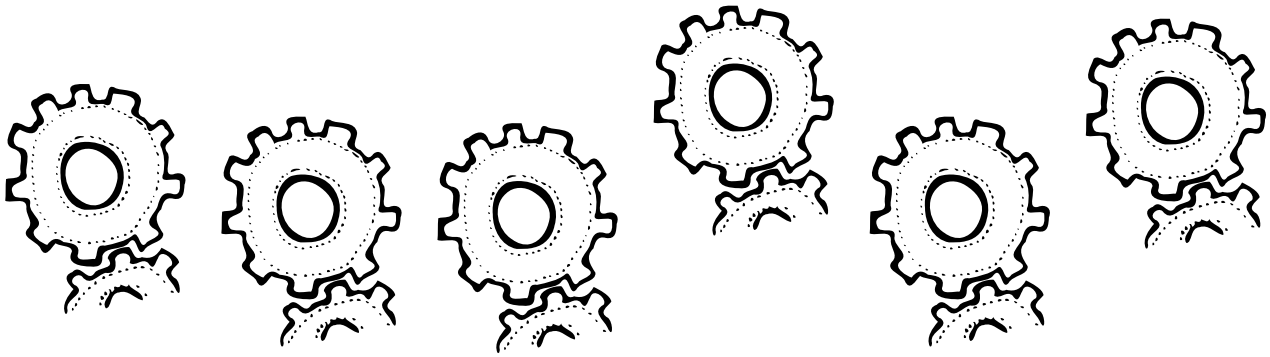

How many chairs? __

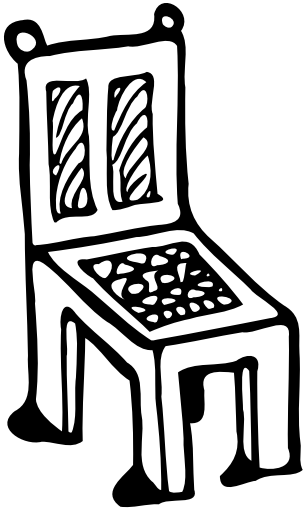

How many tags? __

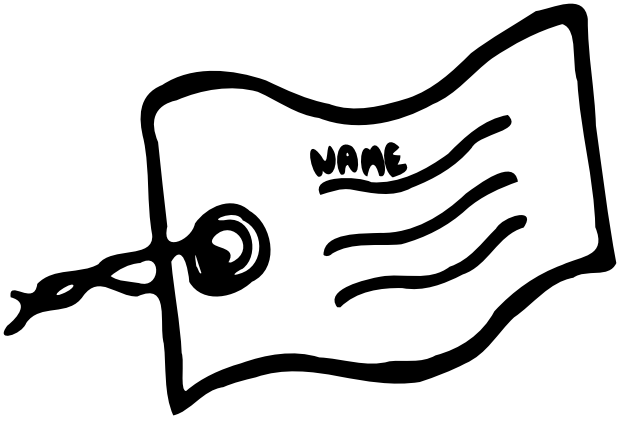

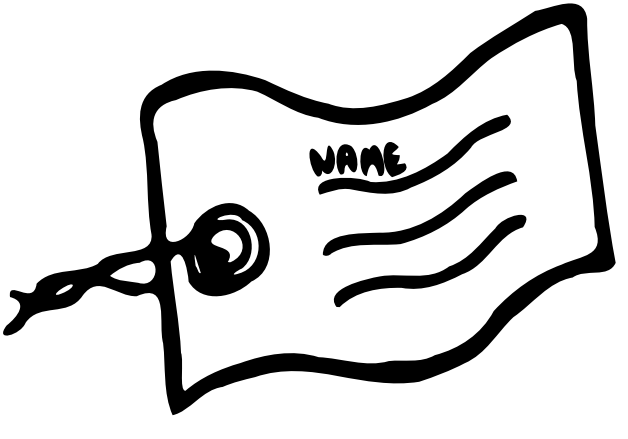

Name

Date

How many chairs? 1

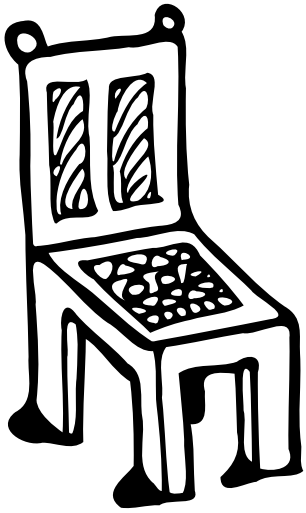

How many tags? 2

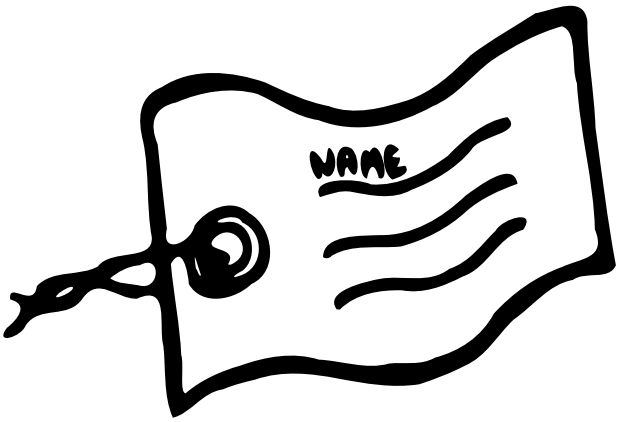

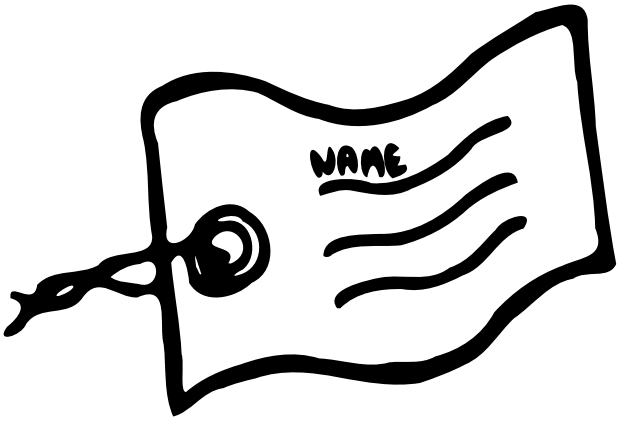

How many jars? __

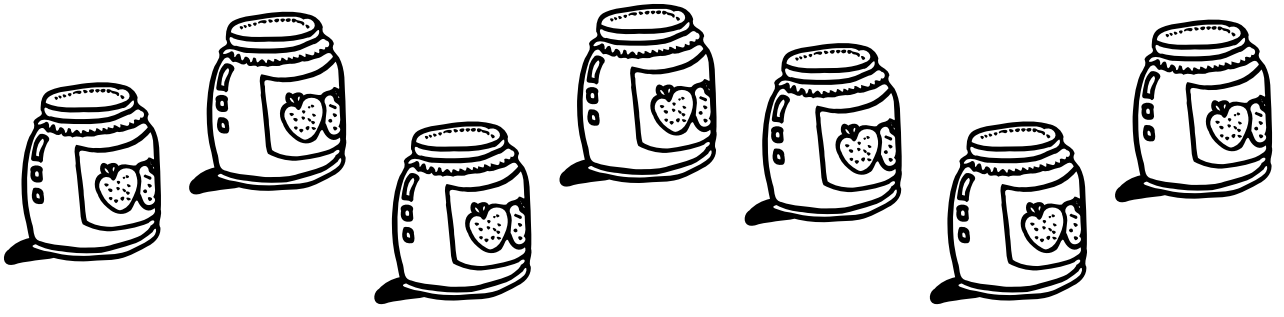

How many zips? __

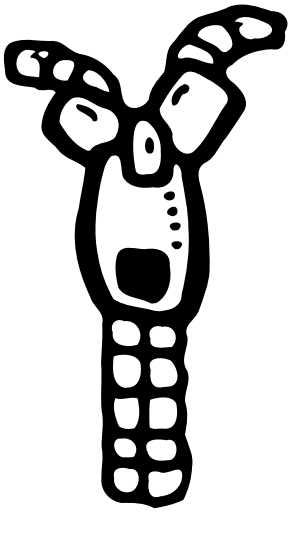

Name

Date

How many jars? 7

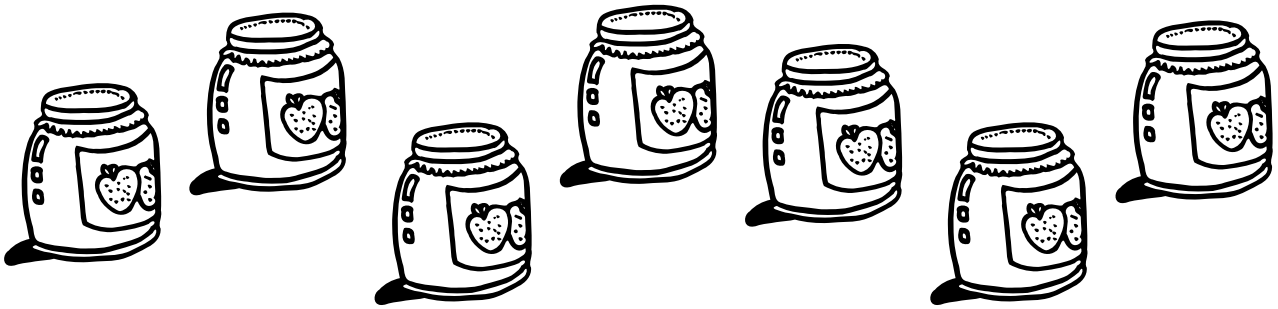

How many zips? 1

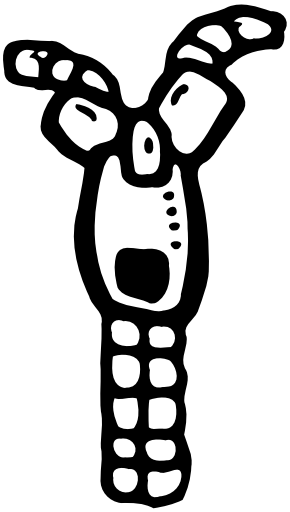

Draw 3 cats.

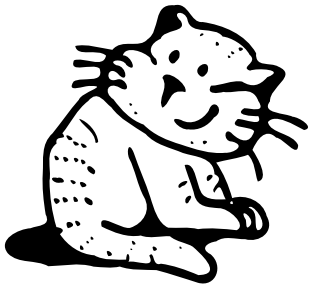

Draw 1 bus.

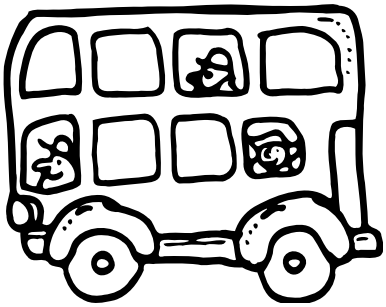

Name

Date

Draw 3 cats.

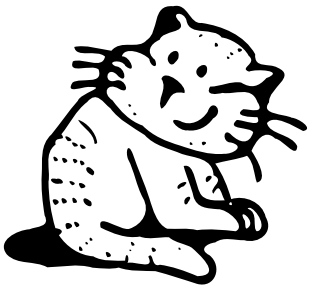

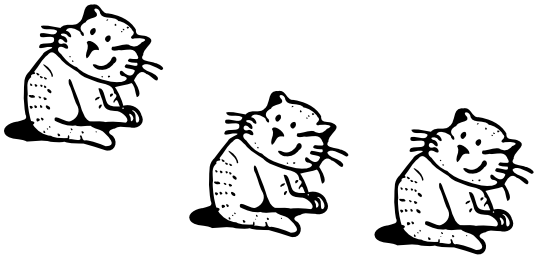

Draw 1 bus.

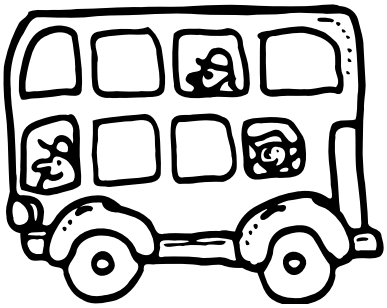

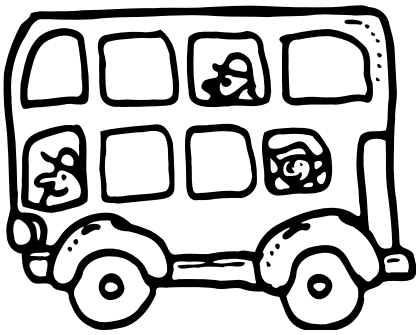

Draw 5 cots.

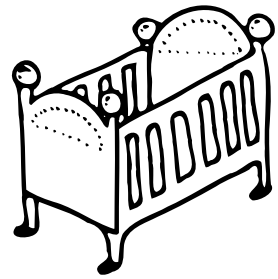

Draw 6 nuns.

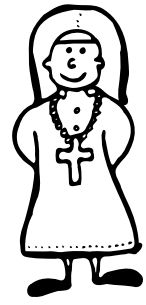

Name

Date

Draw 5 cots.

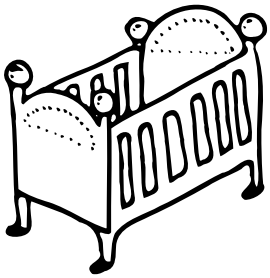

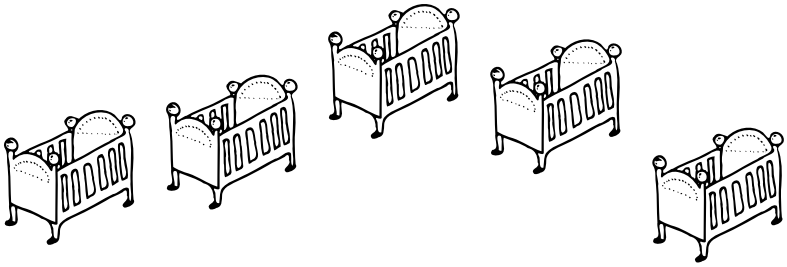

Draw 6 nuns.

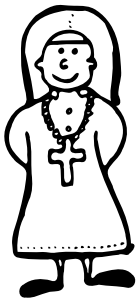

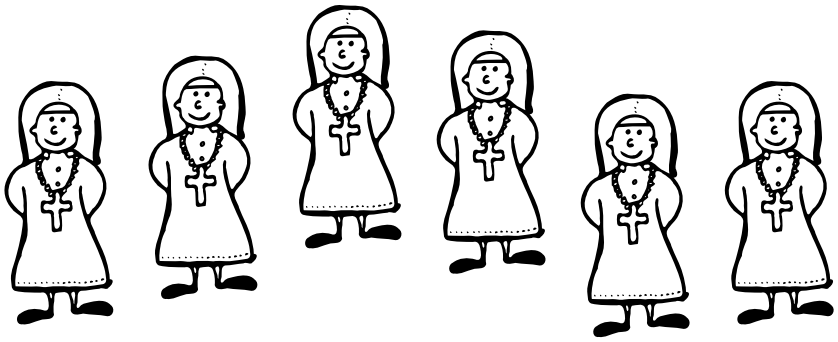

Draw 3 tails.

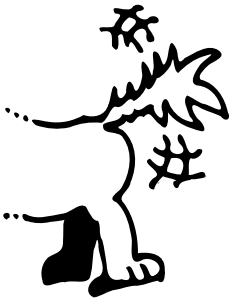

Draw 5 pins.

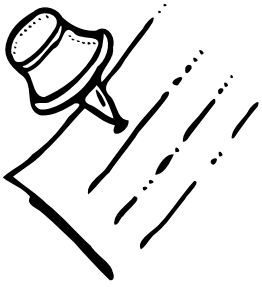

Name

Date

Draw 3 tails.

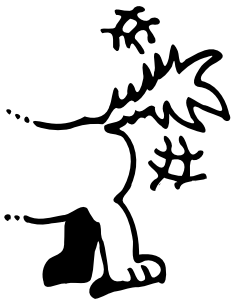

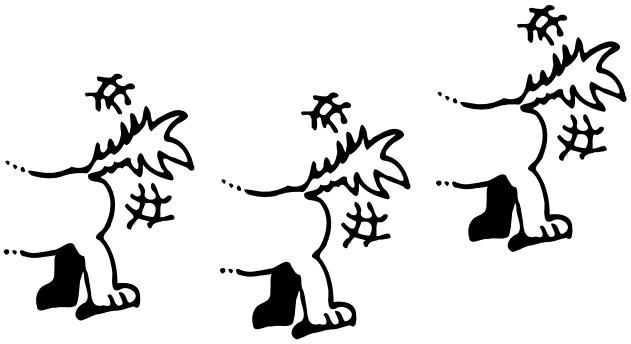

Draw 5 pins.

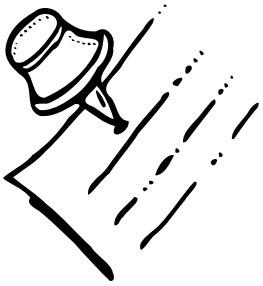

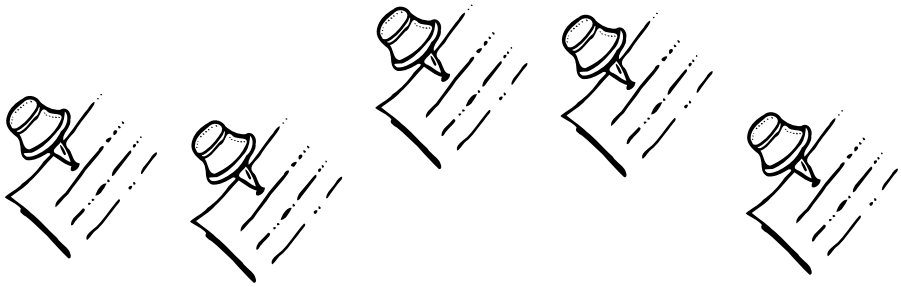

Draw 3 rods.

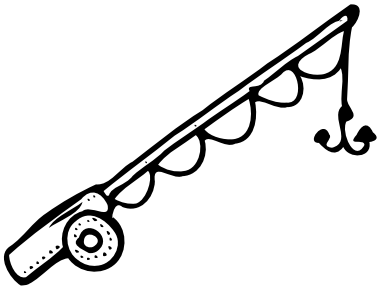

Draw 6 buses.

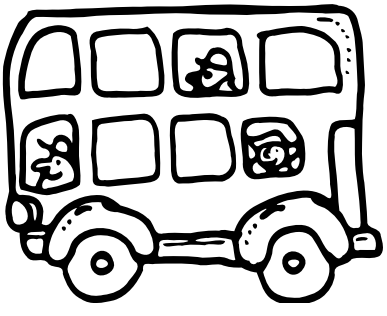

Name

Date

Draw 3 rods.

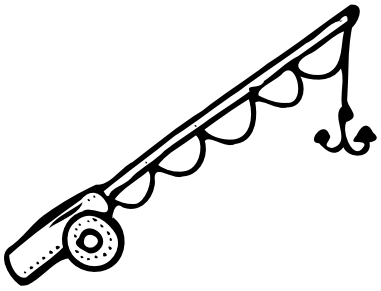

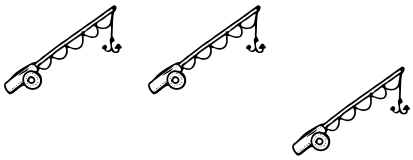

Draw 6 buses.

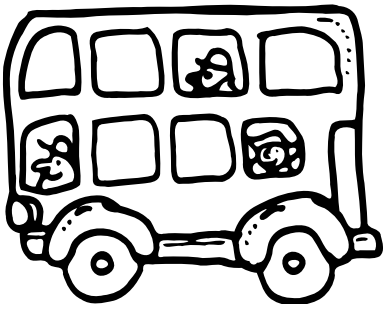

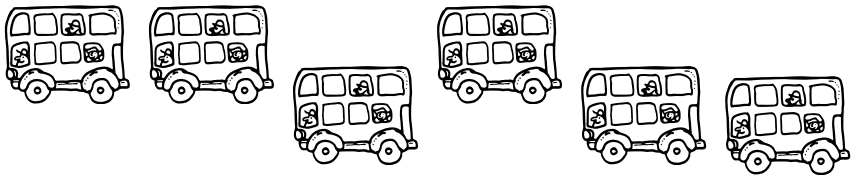

Color 3 pots.

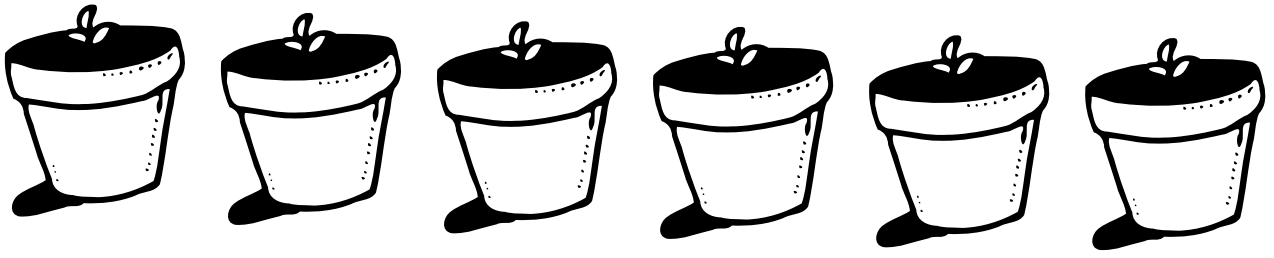

Color 4 men.

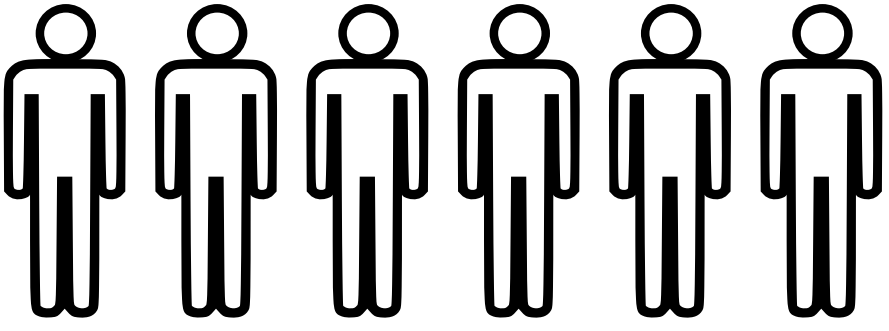

Color 1 can.

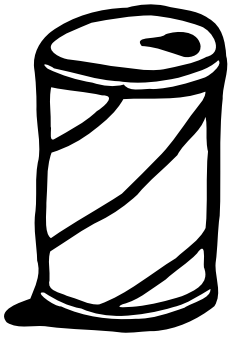

Color 1 hut.

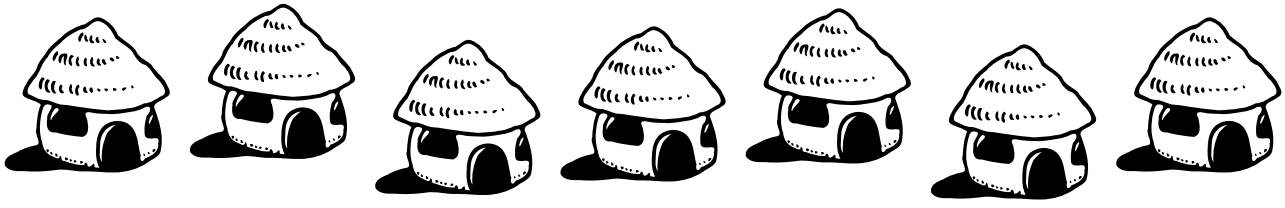

Color 2 faces.

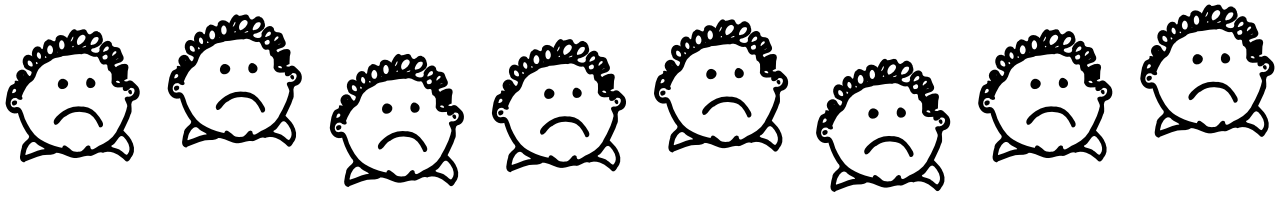

Color 3 tags.

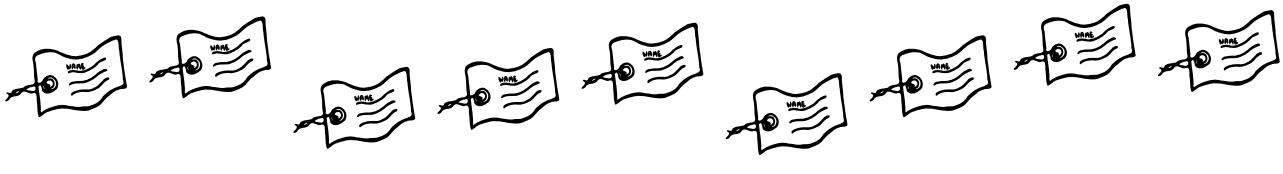

Color 4 pods.

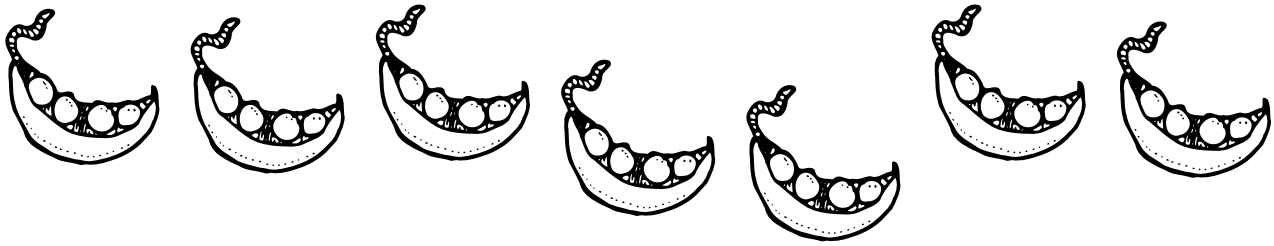

Color 3 nuts.

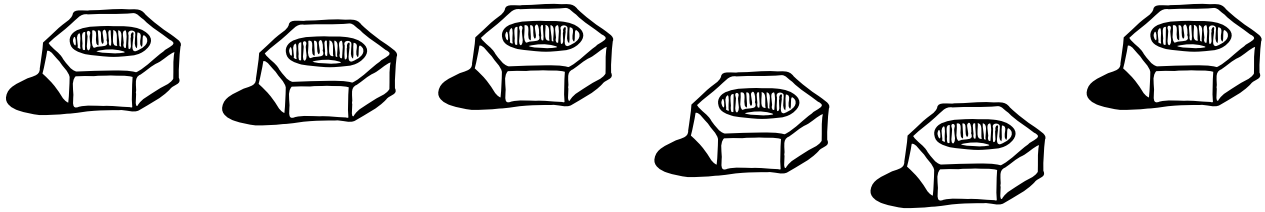

Color 5 cups.

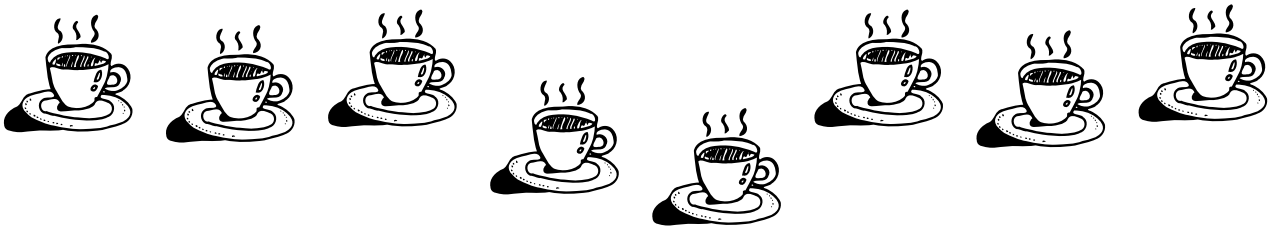

Color 4 hens.

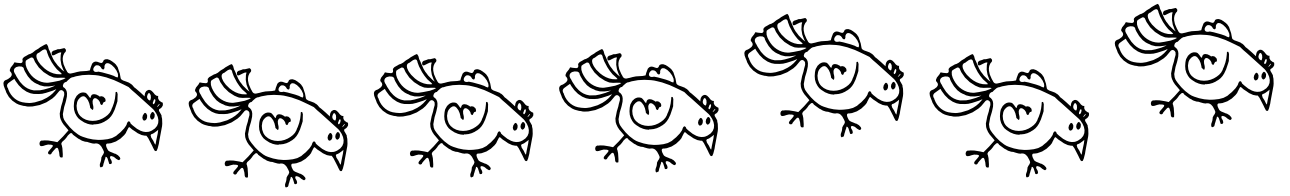

Color 5 pins.

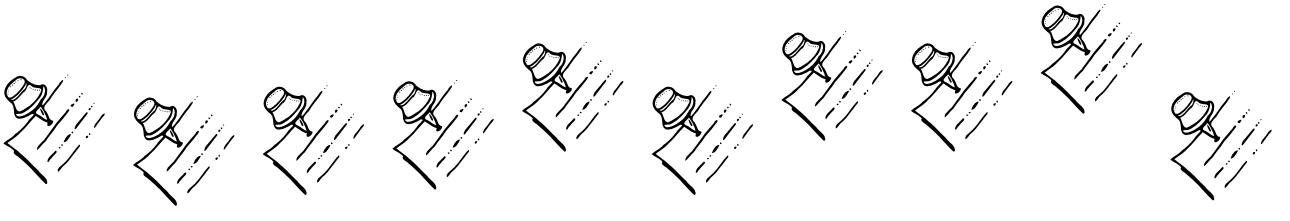

Color 3 beds.

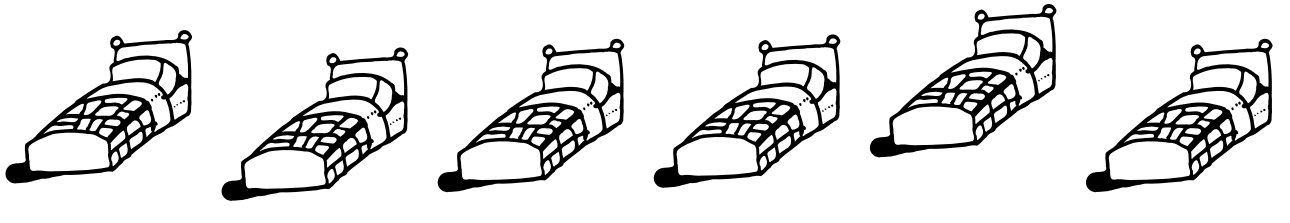

Color 5 bags.

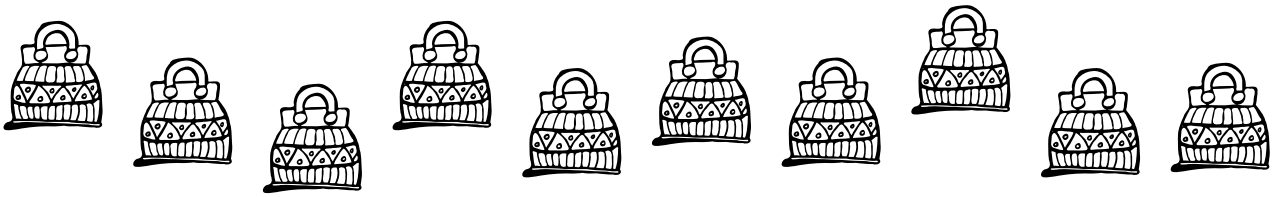

Color 3 pins.

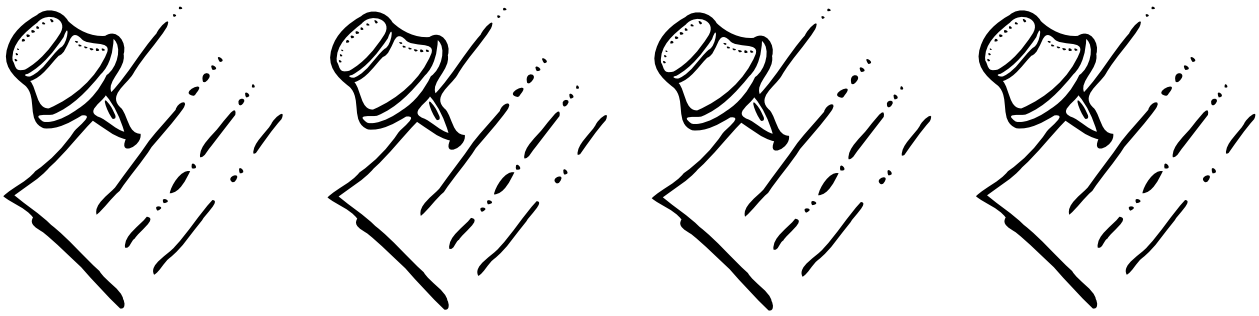

Color 4 nuts.

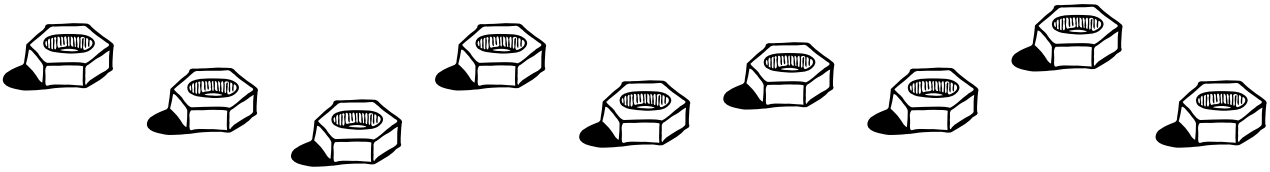

How many boxes? __

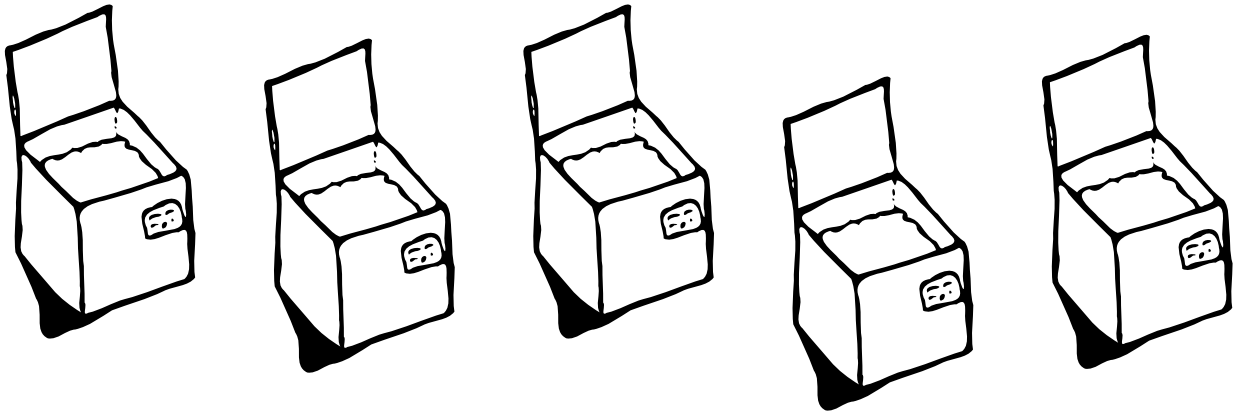

How many pigs? __

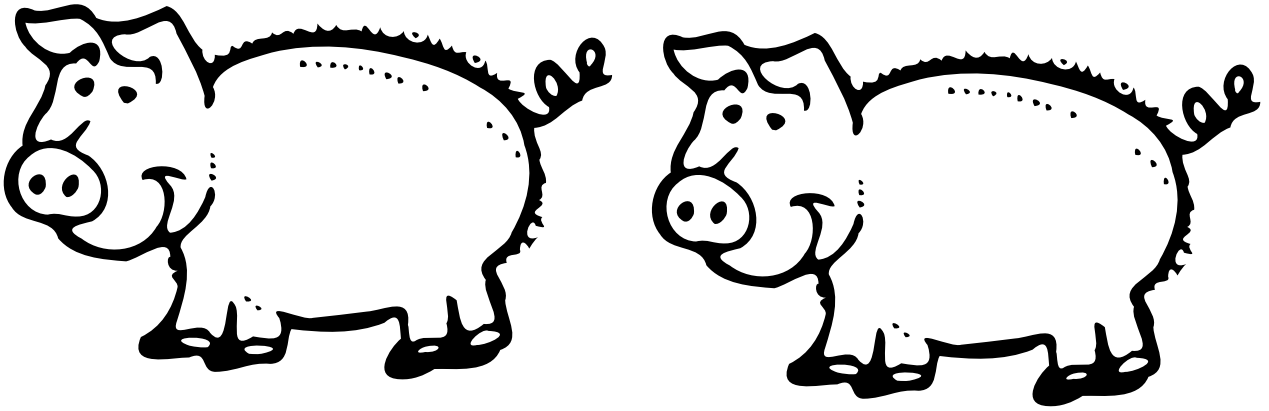

Name

Date

How many boxes? 5

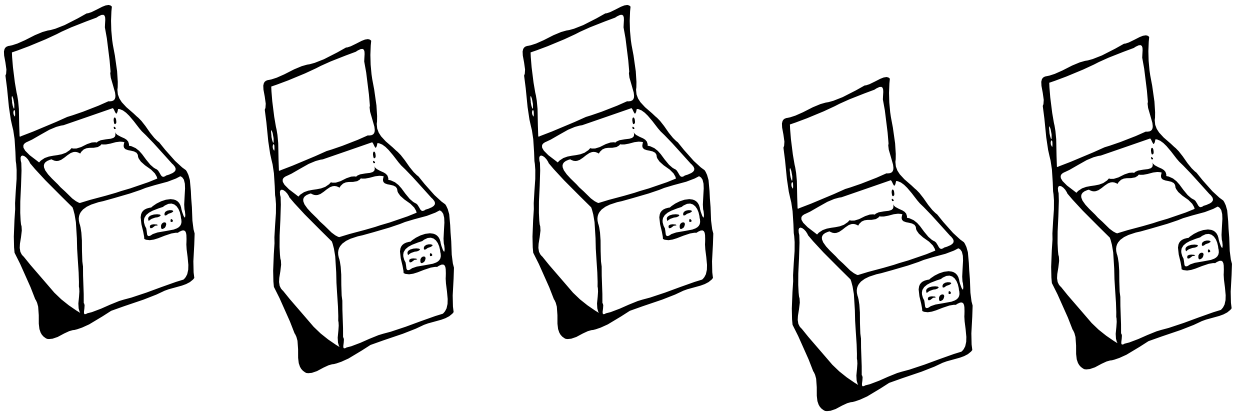

How many pigs? 2

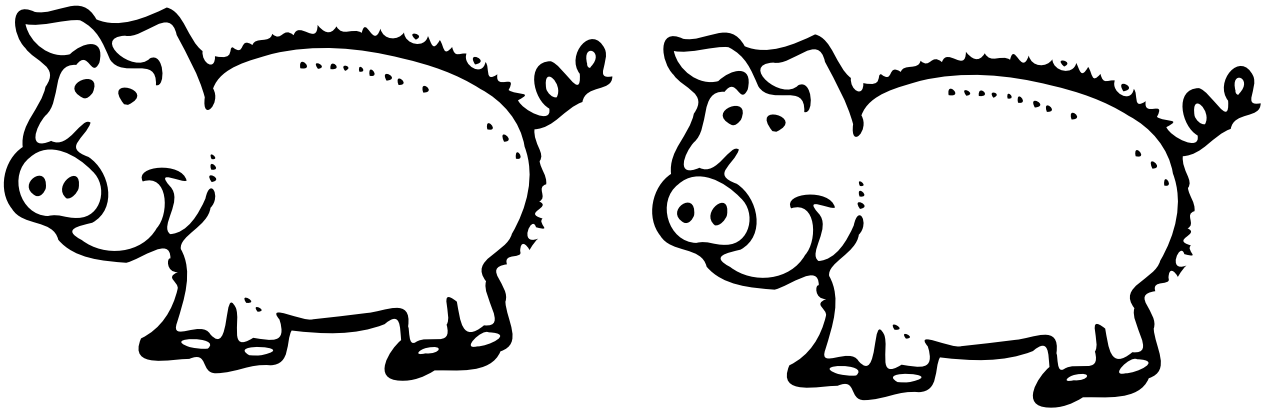

How many pods? __

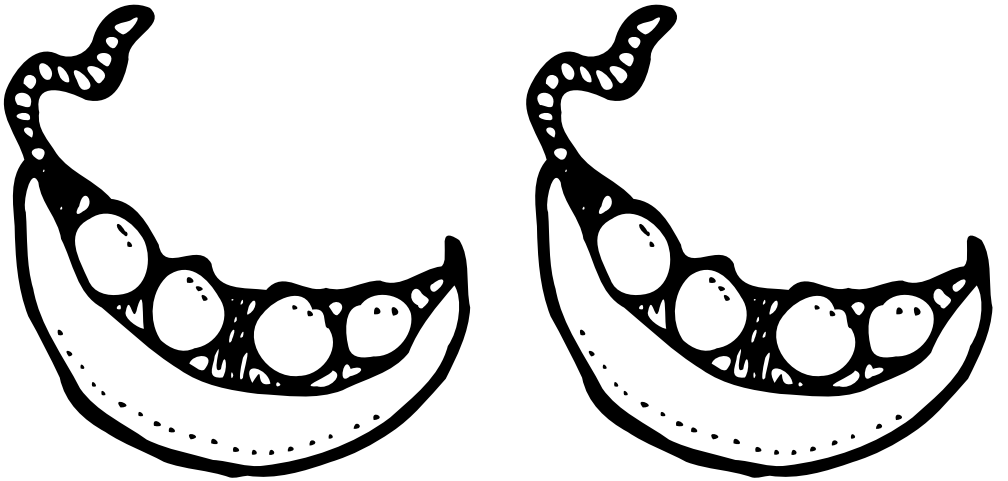

How many wigs? __

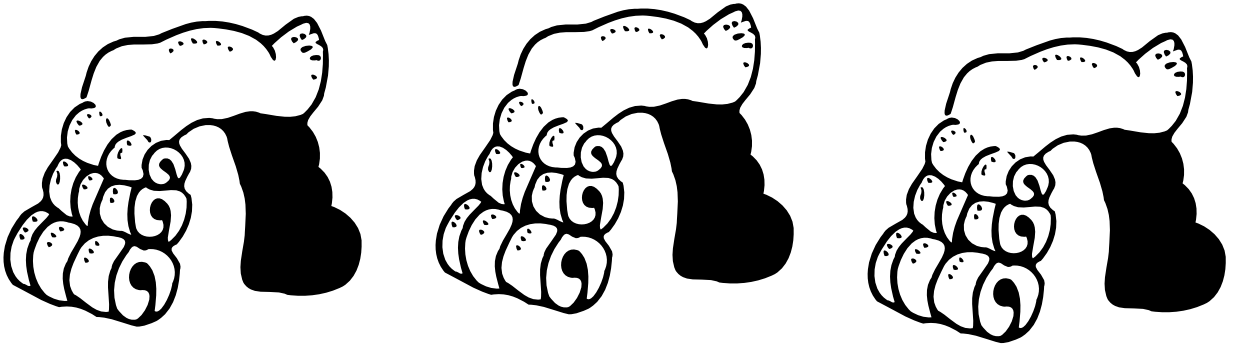

Name

Date

How many pods? 2

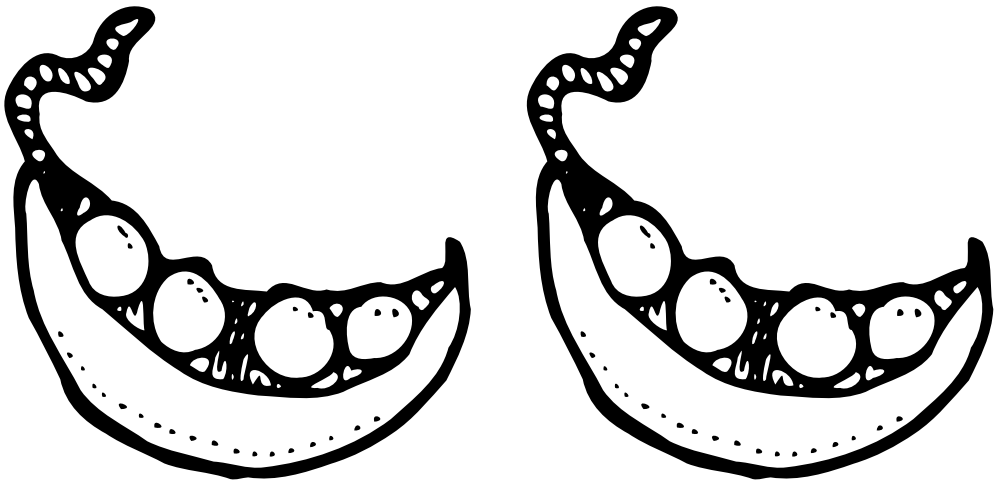

How many wigs? 3

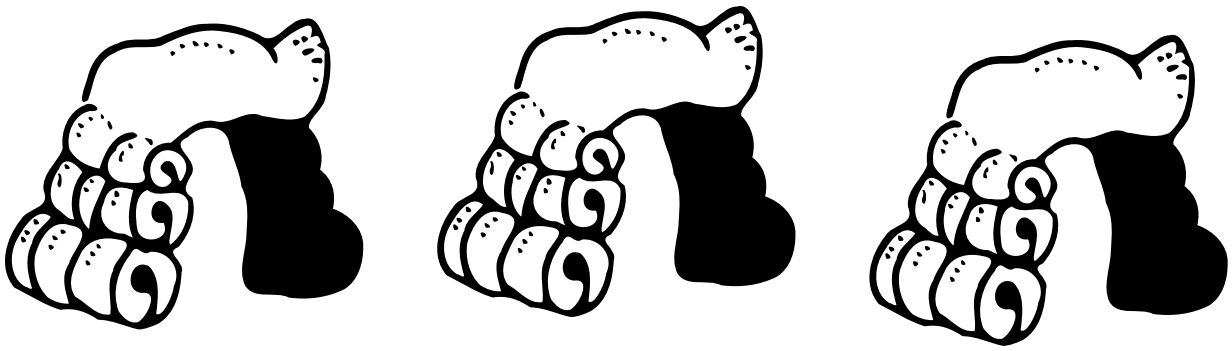

How many pins? __

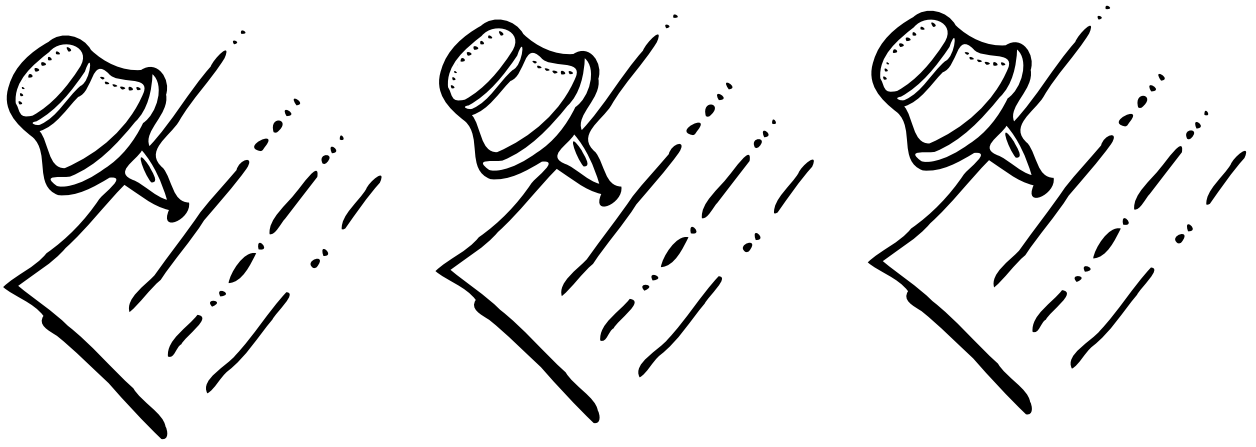

How many sixes? __

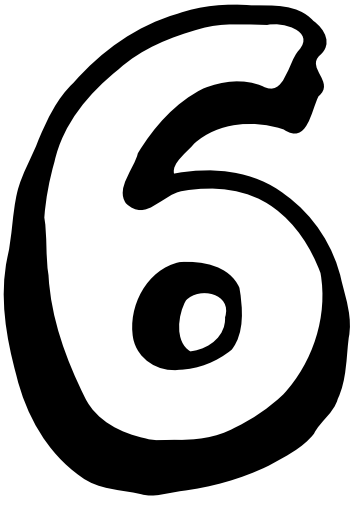

Name

Date

How many pins? 3

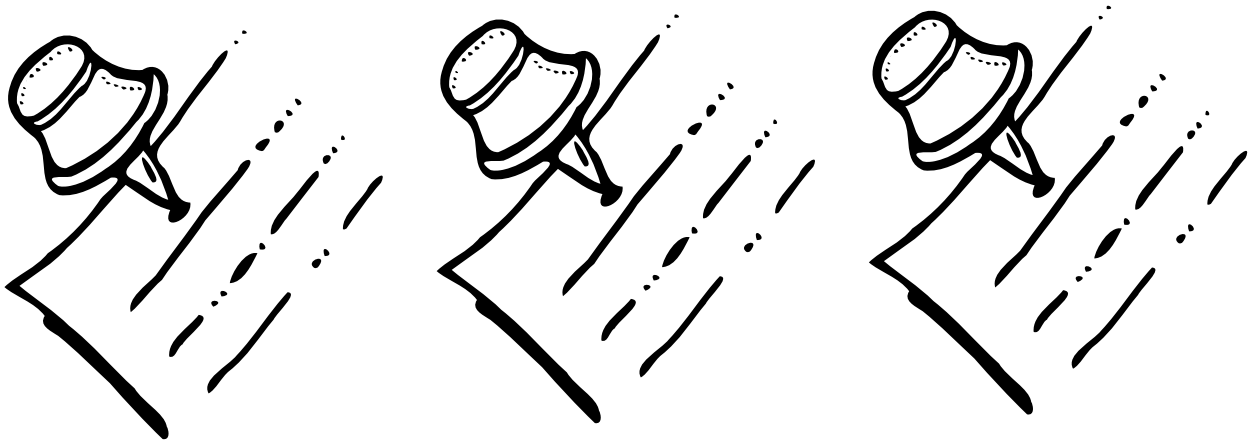

How many sixes? 1

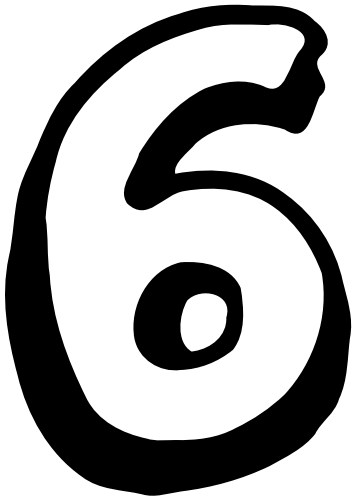

How many pens? __

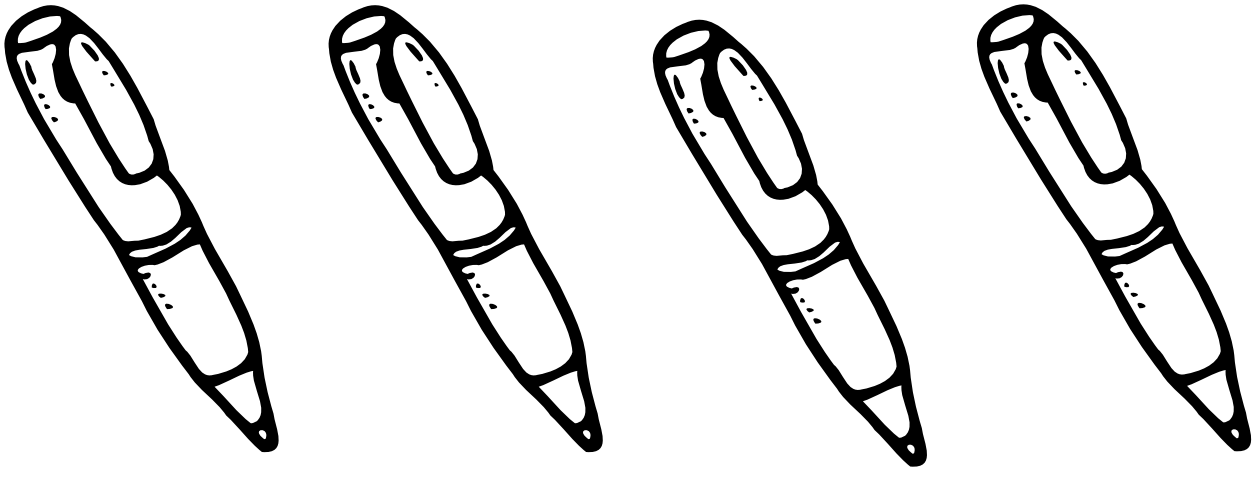

How many cans? __

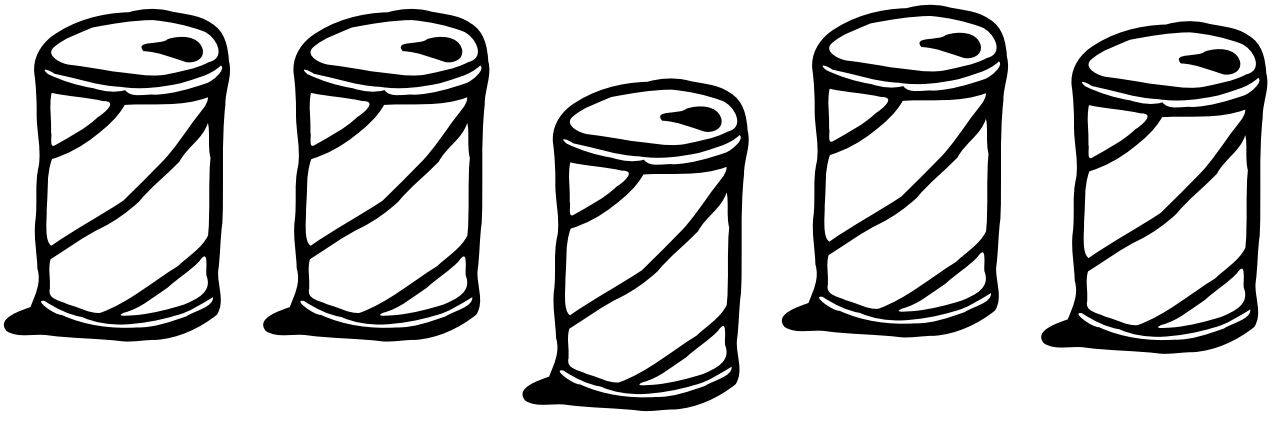

Name

Date

How many pens? 4

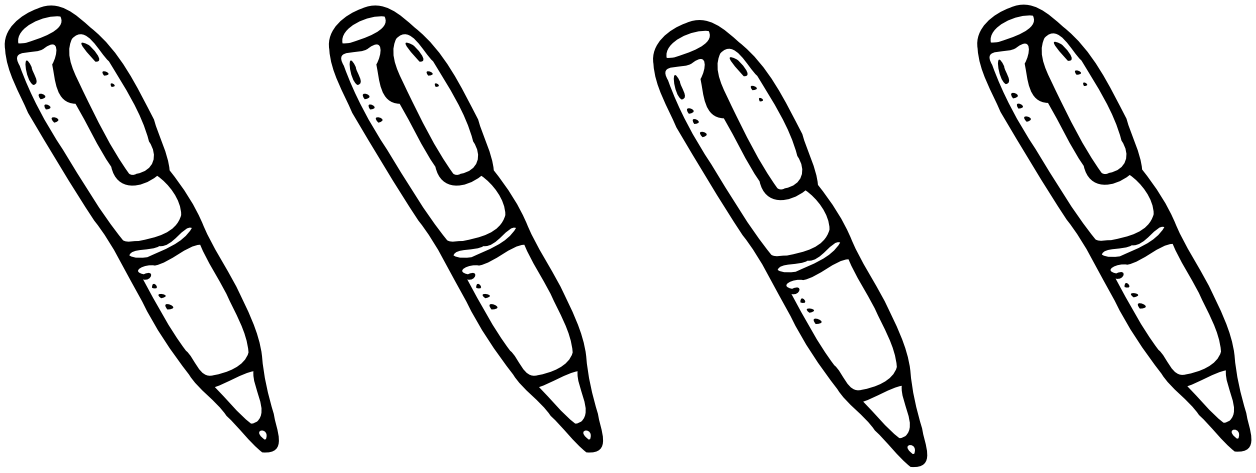

How many cans? 5

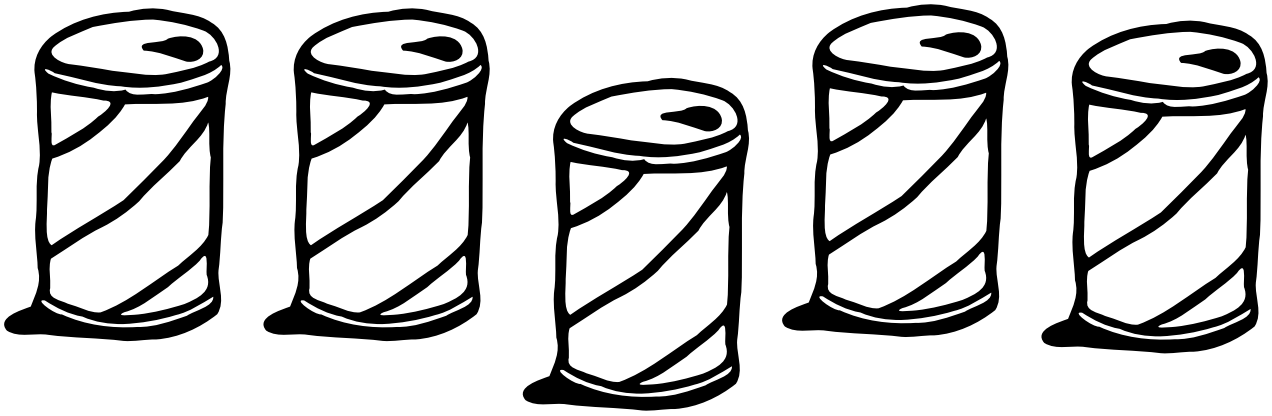

How many tails? __

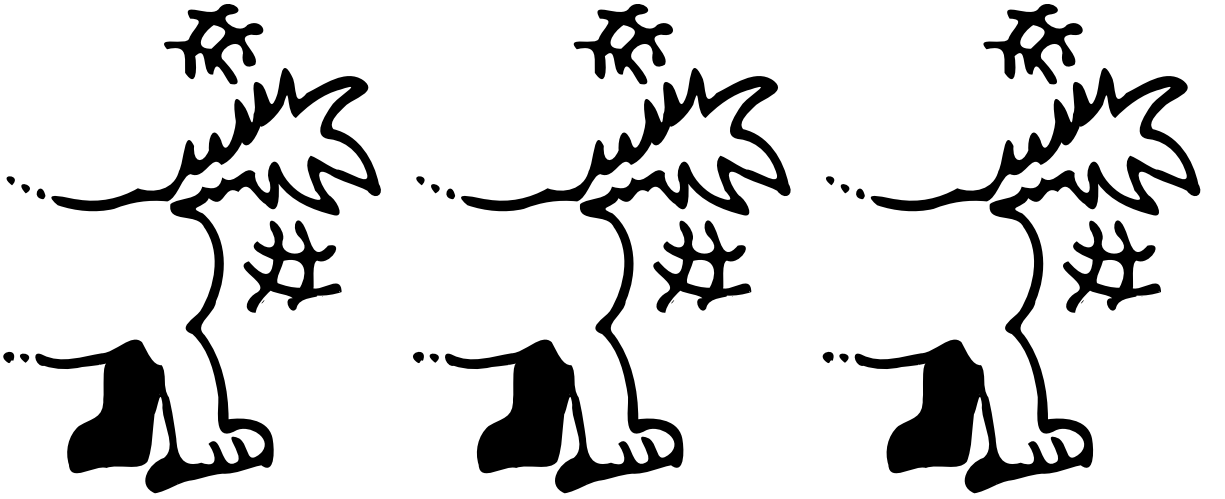

How many suns? __

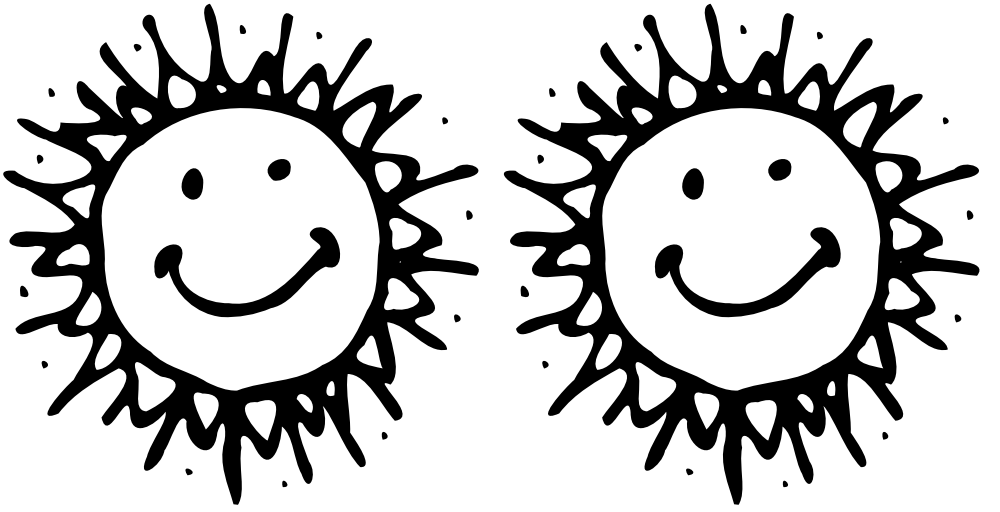

Name

Date

How many tails? 3

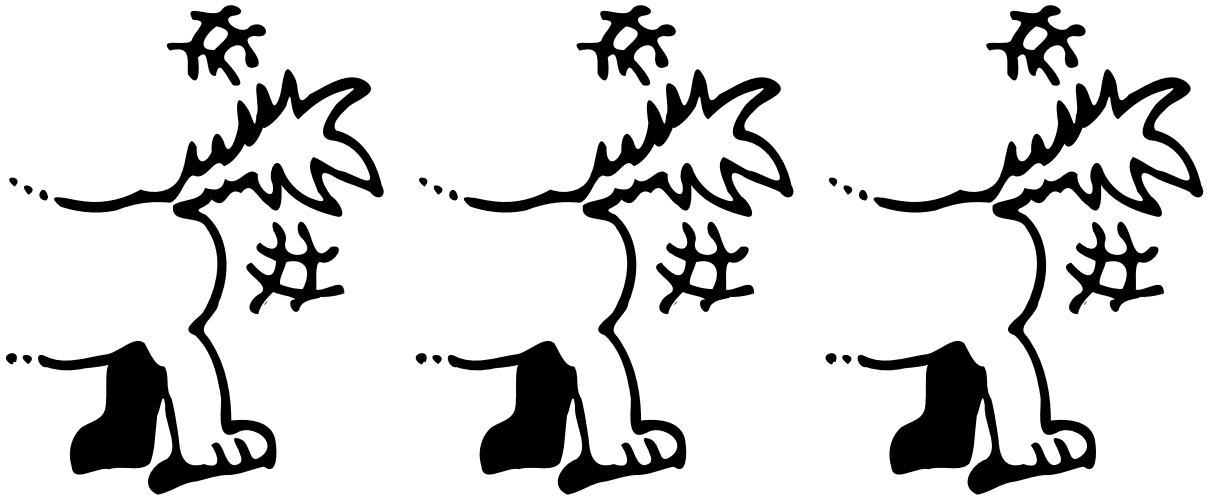

How many suns? 2

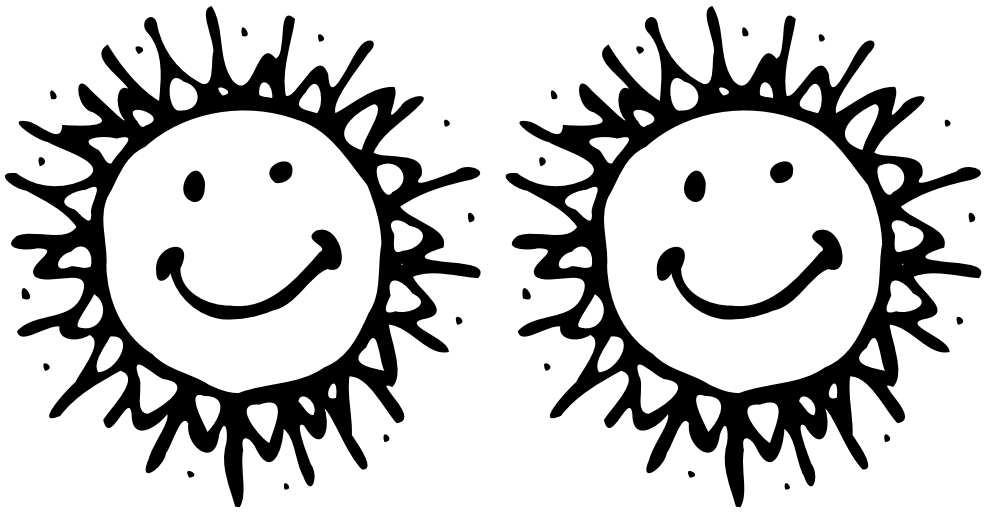

How many nets? __

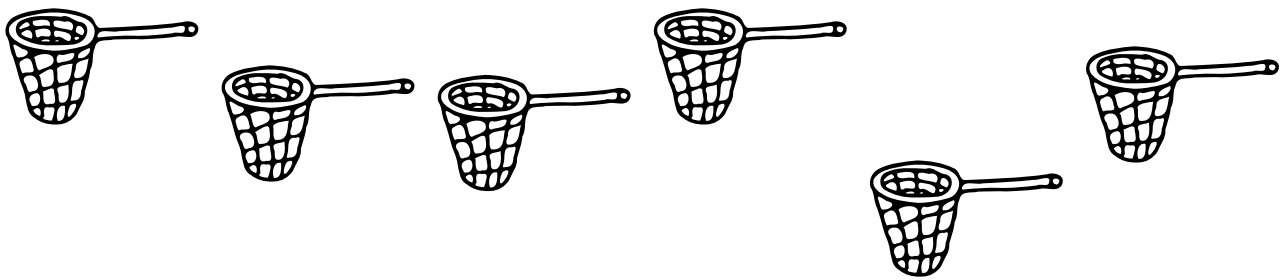

How many jugs? __

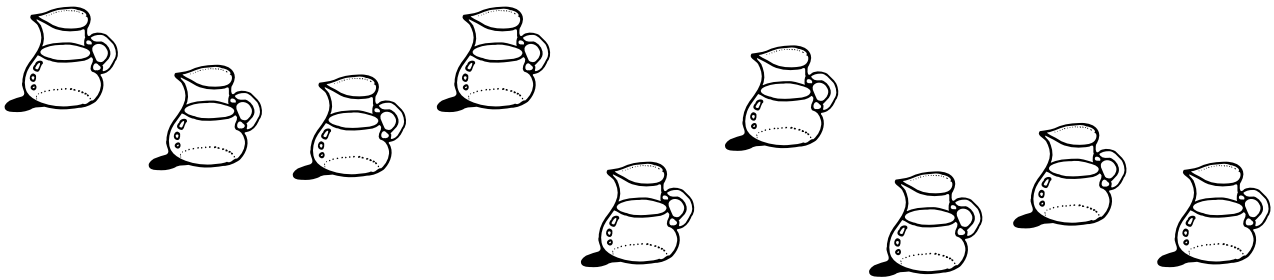

Name

Date

How many nets? 6

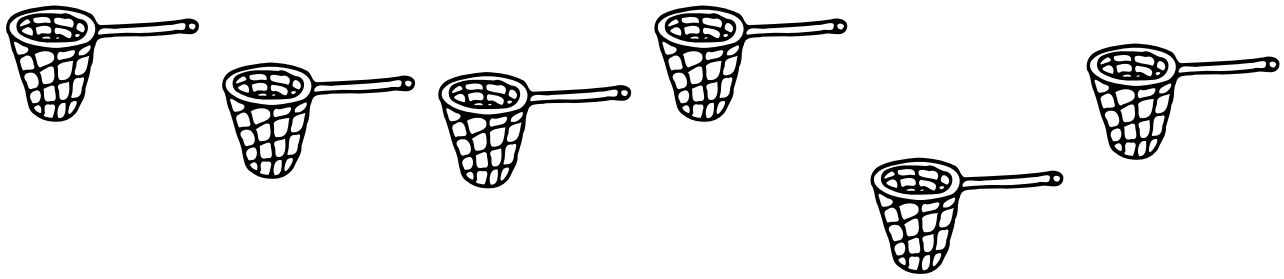

How many jugs? 9

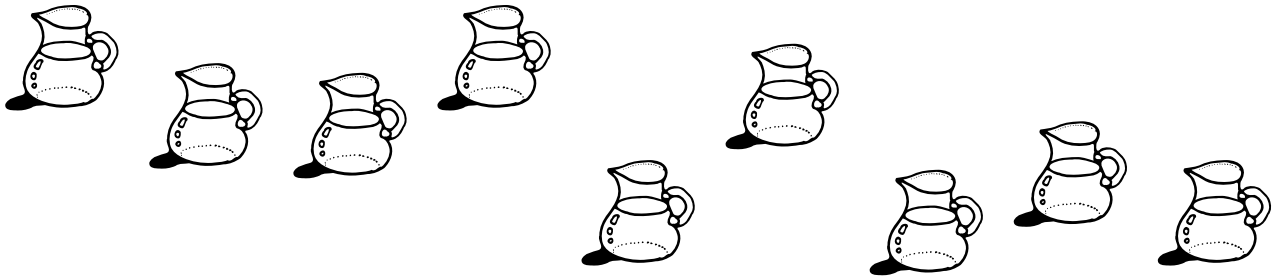